Up to 10 Addition

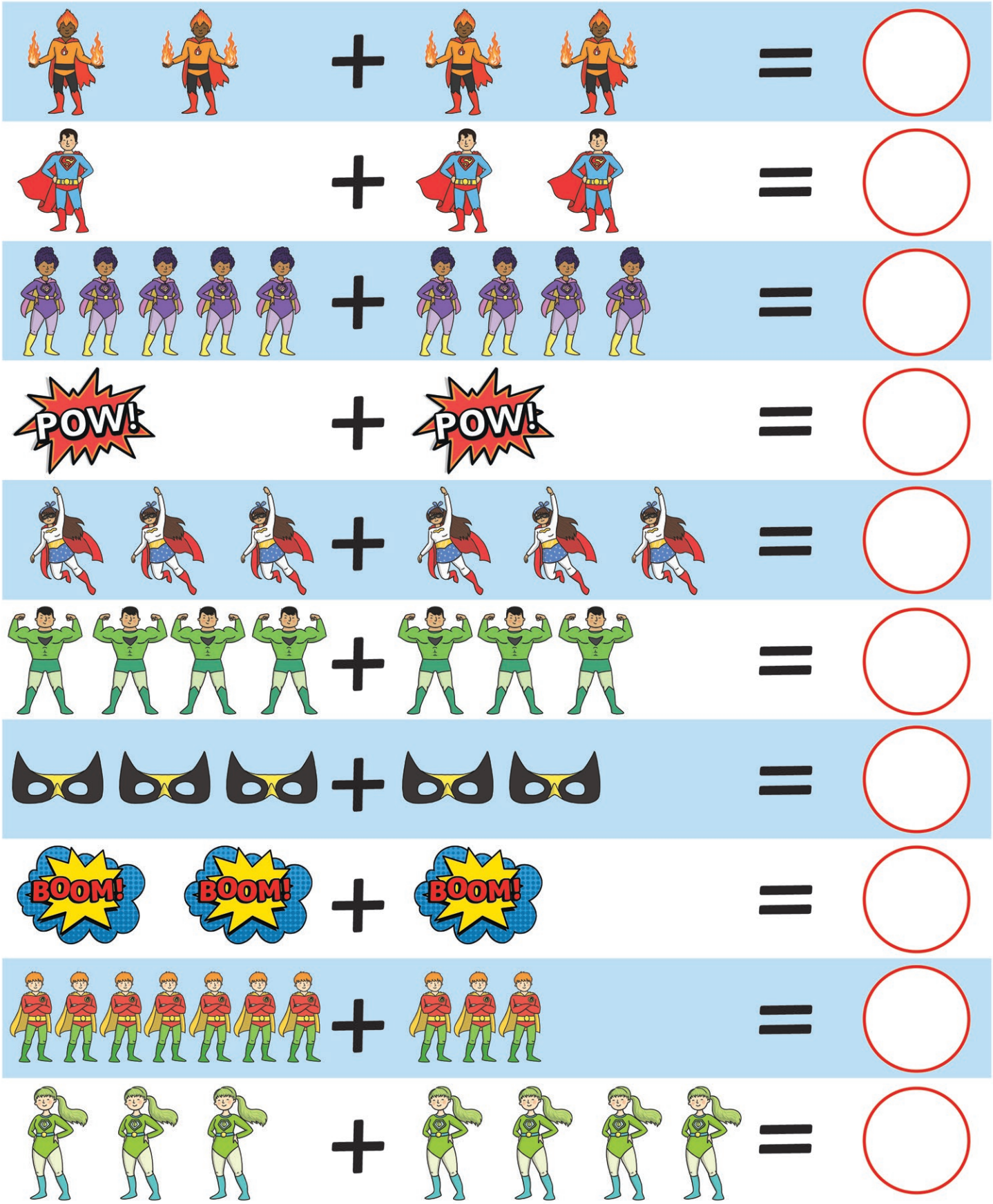

Write down the answers in the circles.