◀ Gmail 16:17 Fri 12 Jun 29%
content.twinkl.co.uk

Odd and Even Ladybirds

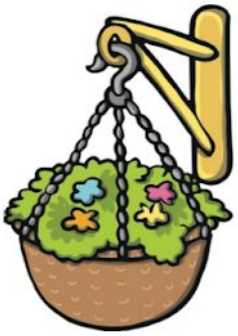

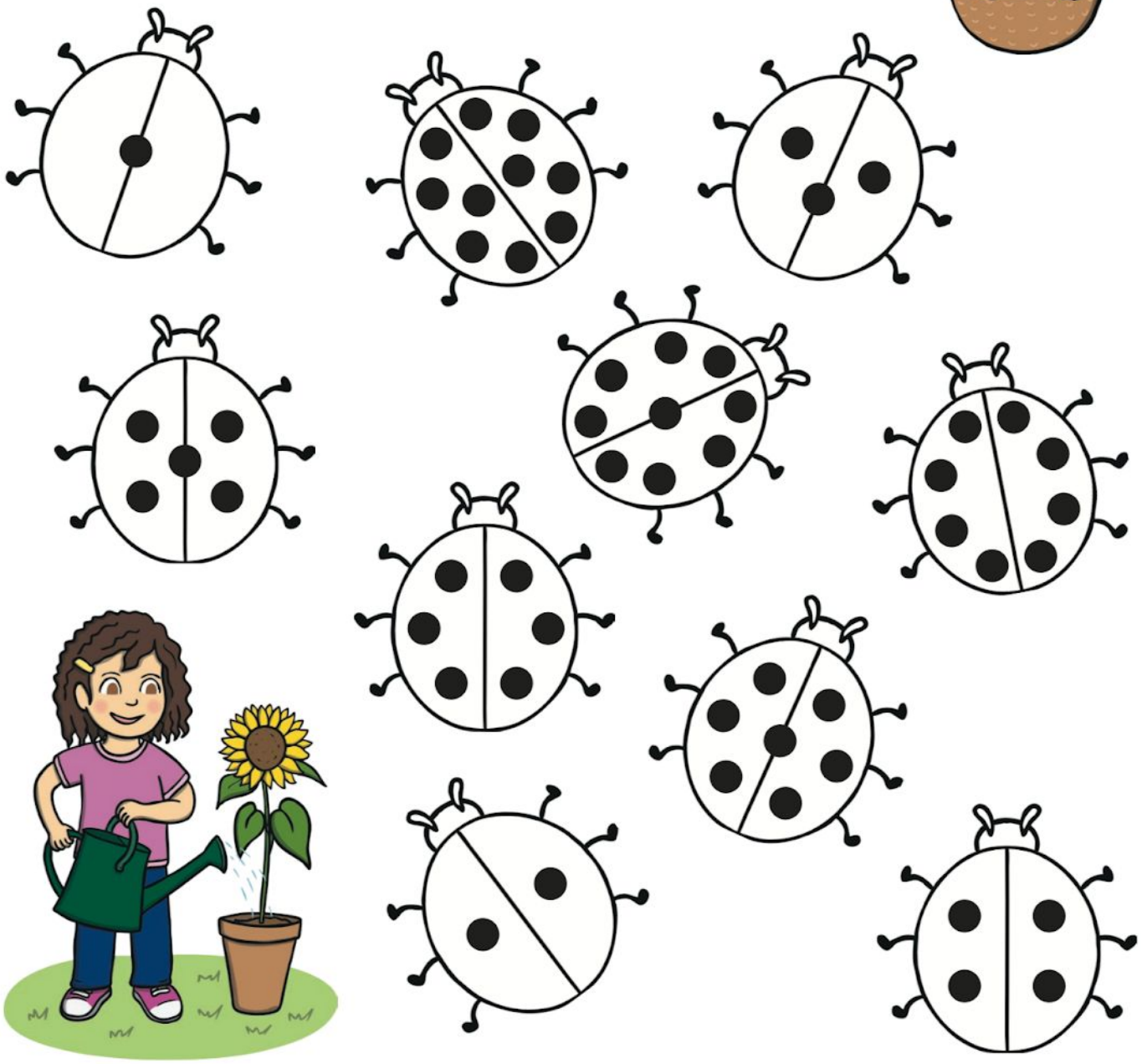

There are lots of ladybirds in the garden. Count the spots and colour the ladybirds.

Colour the ladybirds with an even number of spots **yellow**.

Colour the ladybirds with an odd number of spots **red**.

What odd numbers did you find on the **red** ladybirds?

What even numbers did you find on the **yellow** ladybirds?

visit twinkl.com