Finding Durations of Time

1 How long did Lulu take for each of the following activities?

(a)

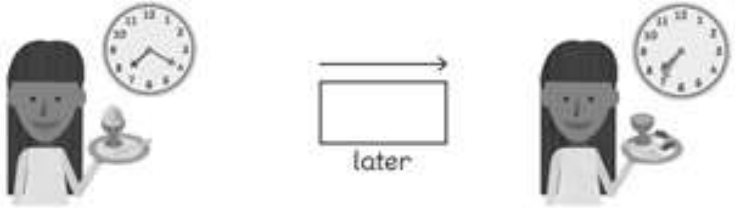

(b)

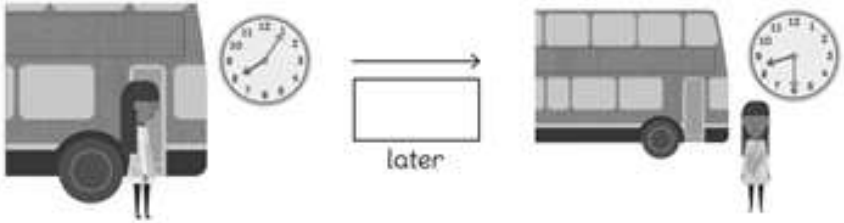

(c)

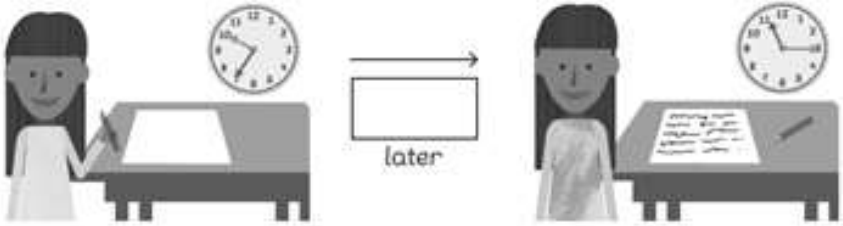

2 Write down the correct times in the table.

start time	What time will it be in 15 minutes?	What time will it be in 40 minutes?
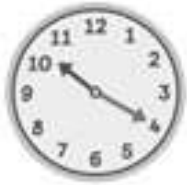		
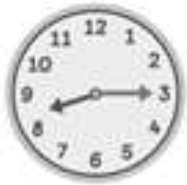		
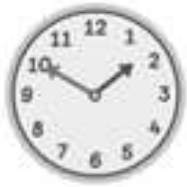		
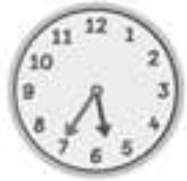		
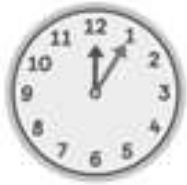		