2 Count in tens and ones.
Write the missing numbers.

(a)

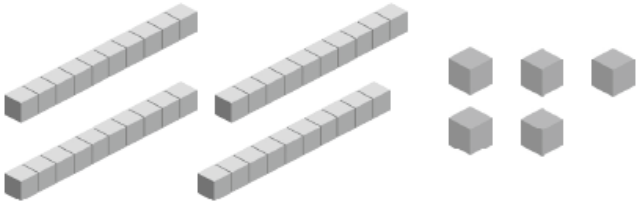

tens	ones

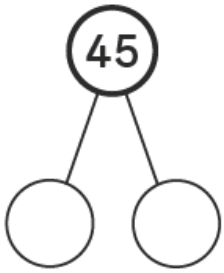

45 = ☐ tens ☐ ones

(b)

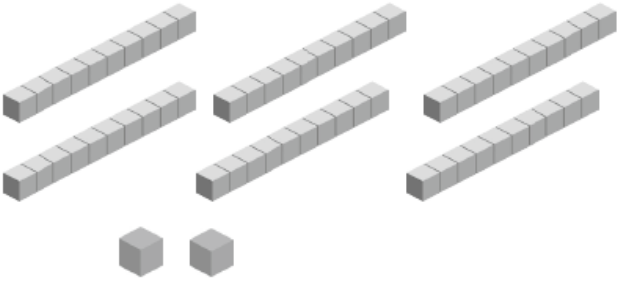

tens	ones

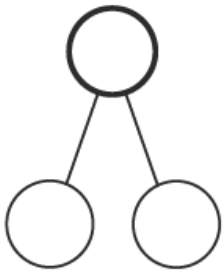

☐ = ☐ tens ☐ ones

(c)

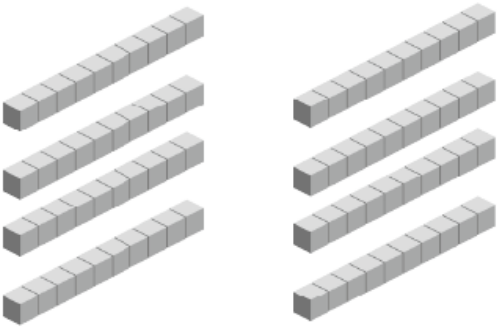

tens	ones

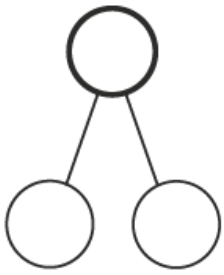

☐ = ☐ tens ☐ ones